ixamBee Prepare 50% Faster

- Question No. 1

The All India Institute of Medical Sciences (AIIMS), Bilaspur, is located in which of the following states?

Options :

1. Gujarat
2. Uttar Pradesh
3. Himachal Pradesh
4. Telangana
5.

Answer : Himachal Pradesh

- Question No. 2

Which Indian shuttler won a Gold at Commonwealth Games 2022 in Birmingham?

Options :

1. PV Sindhu
2. Saina Nehwal
3. Gayatri Gopichand
4. Sayali Gokhale
5.

Answer : PV Sindhu

- Question No. 3

The International Finance Facility for Education (IFFEd) was launched at the Transforming Education Summit in September _____ by the United Nations.

Options :

1. 2019

ixamBee Prepare 50% Faster

2. 2021
3. 2022
4. 2020
5.

Answer : 2022

- Question No. 4

Pandit Bhimsen Joshi became the most popular artist of which Gharana?

Options :

1. Gwalior Gharana
2. Mewati Gharana
3. Kirana Gharana
4. Patiala Gharana
5.

Answer : Kirana Gharana

- Question No. 5

Which country won the gold medal in the Commonwealth Games 2022 by defeating India in the women's cricket final?

Options :

1. England
2. Australia
3. Bangladesh
4. Pakistan
5.

Answer : Australia

ixamBee Prepare 50% Faster

- Question No. 6

Which of the following trophic levels (in the pyramid of number) has maximum number of individuals?

Options :

1. Secondary consumers
2. Producers
3. Primary consumer
4. Tertiary consumers
5.

Answer : Producers

- Question No. 7

Which of the following elements does NOT belong to the 2nd period of the periodic table?

Options :

1. Be
2. Li
3. B
4. He
5.

Answer : He

- Question No. 8

Which of the following pairs represents biodegradable materials?

Options :

1. Silver foil : Wool
2. Iron nails: Wool
3. Silver foil : Iron nails

4. Leather belt : Wool
5.

Answer : Leather belt : Wool

- Question No. 9

In 2015, how many United Nations members adopted Sustainable Development Goals?

Options :

1. 193
2. 150
3. 112
4. 120
5.

Answer : 193

- Question No. 10

A student was given 4 solutions to test with a universal indicator. He reported pH values as solution I: 3, Solution II: 5, Solution III: 7, Solution IV: 9. Which of the following represents a strong alkaline solution?

Options :

1. Solution III
2. Solution II
3. Solution IV
4. Solution I
5.

Answer : Solution IV

- Question No. 11

Doctors use a/an _____ to listen the sounds of various organs in the human body.

Options :

1. proctoscope
2. otoscope
3. stethoscope
4. ophthalmoscope
5.

Answer : stethoscope

- Question No. 12

The Rajasthan Government launched the 512 new Indira Rasoi from which place, in September 2022?

Options :

1. Jaipur
2. Udaipur
3. Jodhpur
4. Kota
5.

Answer : Jodhpur

- Question No. 13

Which of the following statements is INCORRECT about the subkingdom Protozoa?

Options :

1. They are mostly aquatic organisms.
2. They are unicellular organisms.
3. They can't move from one place to another.
4. Mode of nutrition is holozoic.
5.

Answer : They can't move from one place to another.

ixamBee Prepare 50% Faster

- Question No. 14

When did the Sangeet Natak Akademi adopt its Memorandum of Association?

Options :

1. 11 January 1962
2. 11 November 1961
3. 11 September 1961
4. 11 December 1961
5.

Answer : 11 September 1961

- Question No. 15

In 2019, the Honourable Supreme Court ordered the demolition of five apartments in Ernakulam's Maradu Municipality for violation of which rules and regulations?

Options :

1. National Green Tribunal Act
2. The Water (Prevention and Control of Pollution) Act
3. Coastal Regulation Zone (CRZ) Rules
4. The Hazardous Waste Management Regulations
5.

Answer : Coastal Regulation Zone (CRZ) Rules

- Question No. 16

The Thiksey Monastery, the famous Buddhist building is located in which State/UT of India?

Options :

1. Ladakh
2. Pondicherry

ixamBee Prepare 50% Faster

3. Himachal Pradesh
4. Kerala
5.

Answer : Ladakh

- Question No. 17

Sathiyan Gnanasekaran won a bronze medal in the Commonwealth Games 2022 by defeating Paul Drinkhall of England in which of the following events?

Options :

1. Cricket
2. Chess
3. Badminton
4. Table tennis
5.

Answer : Table tennis

- Question No. 18

Which of the following is an example of folk instrument?

Options :

1. Giddha
2. Munari
3. Loor
4. Khanjari
5.

Answer : Khanjari

- Question No. 19

The deficiency of which vitamin causes anaemia?

Options :

1. Vitamin E
2. Vitamin D
3. Vitamin B3
4. Vitamin 12
5.

Answer : Vitamin 12

- Question No. 20

Which of the following folk dances is performed by the tribes of Araku Valley in Visakhapatnam District?

Options :

1. Chakri
2. Dhimsa
3. Kajari
4. Wancho
5.

Answer : Dhimsa

- Question No. 21

The average age of a husband and a wife was 25 years when they were married 4 years ago. The average age of the husband, the wife, and their child, who was born during the interval is 20 years now. How old is the child now?

Options :

1. 1 year
2. 2.5 years
3. 3 years
4. 2 years

5.

Answer : 2 years

- Question No. 22

Reena reaches a party 20 minutes late if she walks at the speed of 3 km/h from her house. If she increases her speed to 4 km/h, she will reach 30 minutes early What is the distance between her home and the venue?

Options :

1. 30 km
2. 10 km
3. 40 km
4. 20 km
5.

Answer : 10 km

- Question No. 23

A group has boys and girls in the ratio 16/2 : 15/3, If I boy and 3 girls join in, the ratio becomes ½ : 1/3. Find the number of girls originally in the group

Options :

1. 11
2. 28
3. 35
4. 72
5.

Answer : 35

- Question No. 24

A microwave was sold at a loss of 20%. If it was sold for ₹2,000 more, there would have been a gain of 20%. What is the cost price of the microwave?

Options :

1. ₹2,500
2. ₹7,000
3. ₹5,000
4. ₹4,500
5.

Answer : ₹5,000

- Question No. 25

Anu is four times as good as Binni at doing a work. Together they finish the same work in 12 hours. In how many hours will Anu alone finish the work?

Options :

1. 18
2. 21
3. 20
4. 15
5.

Answer : 15

- Question No. 26

Simplify the following.

$$\frac{1\frac{1}{4} \div 1\frac{5}{10}}{-\frac{1}{2} - \frac{2}{3} + \frac{4}{5} - \frac{1}{3} + \frac{1}{5} + \frac{3}{4}}$$

Options :

1. 2/3
2. 5/3
3. 10/3
4. 12/3
5.

Answer : 10/3

- Question No. 27

A racetrack is in the form of a ring whose inner circumference is 220 m, and the outer circumference is 352 m. Find the area of the track [Use π = 22/7]

Options :

1. 6006 m^2
2. 3003 m^2
3. 5005 m^2
4. 4004 m^2
5.

Answer : 6006 m^2

- Question No. 28

Fifty solid metallic cubes, each having 2 m long edges, and ten solid cuboids, each having dimensions 5 m × 4m × 3m are melted and a big solid cube is formed. What is the length of each side of this big cube?

Options :

1. 9 m
2. 7 m
3. 5 m
4. 10 m
5.

Answer : 10 m

- Question No. 29

Sharad invested his assets of ₹ 30,000 in two schemes X and Y on simple interest. The rate of interest on X is 10% p.a. and on Y is 2% p.a. The total interest received in 2 year is ₹ 3,000. Find the sum invested in scheme X.

Options :

1. ₹11,280
2. ₹11,200
3. ₹11,300
4. ₹11,250
5.

Answer : ₹11,250

- Question No. 30

The average weight of 5 people increases by 2 kg if a new person replaces one weighing 60 kg. What is the weight of the new person?

Options :

1. 75 kg
2. 72 kg
3. 70 kg
4. 80 kg
5.

Answer : 70 kg

- Question No. 31

A shopkeeper allows a discount of 20% and then applies VAT of 15% on an item having a marked price of ₹ 2,000. At what price did he sell the item?

Options :

1. ₹1,840
2. ₹1,212
3. ₹1,576
4. ₹2,600
5.

Answer : ₹1,840

- Question No. 32

The time taken by a boat to cover a distance of 60 km downstream is equal to 60% of the time taken by it to cover 75 km upstream. The speed of the stream is 4 km/h. What will be the total time (in hours) that the boat will take to cover 39.2 km in still water and 51.2 km downstream?

Options :

1. 3
2. 4
3. 2.8
4. 2.4
5.

Answer : 3

- Question No. 33

Three taps A, B and C can fill a tank in 10, 18 and 6 hours, respectively. If A is open all the time and B and C are open for one hour each alternatively, starting with B, the task will be fill in

Options :

1. 6 ½ hours
2. 5 hours
3. 6 hours
4. 5 ½ hours
5.

Answer : 5 hours

- Question No. 34

The ratio of money with Kishore to Pradeep is 5: 11 and that with Pradeep to Sandeep is 6: 14. If Kishore has ₹ 570, then Sandeep has (in₹):

Options :

1. 2,456
2. 3,456
3. 3,026
4. 2,926
5.

Answer : 2,926

- Question No. 35

The amount payable on maturity of a certain sum invested for 2 years at the rate of 15% pa. interest compounded 8-monthly is ₹ 18,634. What is the simple interest on the same sum for the same period at 5% p.a.?

Options :

1. ₹1,300
2. ₹1,500
3. ₹1,200
4. ₹1,400
5.

Answer : ₹1,400

- Question No. 36

Find the sum of all three-digit numbers which are divisible by both 20 and 25.

Options :

1. 4500
2. 4300
3. 4200
4. 4400
5.

Answer : 4500

- Question No. 37

If 156 is 20% more than A, then A is what per cent less than 156?

[Give your answer correct to two places after the decimal]

Options :

1. 16.67%
2. 31.20%
3. 14.65%
4. 10.45%
5.

Answer : 16.67%

- Question No. 38

x varies directly as the square of y and inversely as the cube root of z and x=2, when y=4, z=8, What is the value of y when x=3, and z=27

Options :

1. 6, -6
2. 4, -4
3. 1, -1
4. 5, -5
5.

Answer : 6, -6

- Question No. 39

A number is increased by 10% and then decreased by 10%. It is again increased by 20% What is the net change in percent?

Options :

1. 21.6% decrease
2. 20.4% increase
3. 18.8% increase
4. 15.6% decrease
5.

Answer : 18.8% increase

- Question No. 40

What is the least natural number that should be added to 1135 so that the sum is completely divisible by 3, 4, 5, and 6?

Options :

1. 3
2. 4
3. 2
4. 5
5.

Answer : 5

- Question No. 41

Mohit walks 120 m towards south then turning to his right he walks 120 m then turning to his left, he walks 90 m. Again, he turns to his left and walks 120 m. How far is he from his initial position?

Options :

1. 200 m
2. 210 m
3. 190 m
4. 180 m
5.

Answer : 210 m

- Question No. 42

If – means multiplication, × means division, ÷ means addition, and + means subtraction, then what is the value of the following expression?

29 + 93 ÷ 81 × 9 – 18

Options :

1. 102
2. 99
3. 101
4. 98
5.

Answer : 98

- Question No. 43

In a certain code language, 'JSEV' is written as 'MUHX', and 'AFRQ' is written as 'DHUS'. How will 'ZTHN' be written in that language?

Options :

1. CWKQ
2. BWKQ
3. CVKP

4. BVJP
5.

Answer : CVKP

- Question No. 44

In a row of certain students, Karishma is 16th from the left and 18th from the right.

What is the total number of students in the row?

Options :

1. 36
2. 32
3. 33
4. 34
5.

Answer : 33

- Question No. 45

Select the option that is related to the third word in the same way as the second word is related to the first word.

Airplane : Aviation Kerosene :: Car :

Options :

1. Petroleum
2. Kerosene
3. Coal
4. Hydroelectric power
5.

Answer : Petroleum

- Question No. 46

How many such numbers are there in the following string each of which is NOT followed by a symbol?

6 K 5 % L T 8 B 4 G 9 # E Q 7 G 5 $ 9 % U P 3 T 8 & W H 6 R

Options :

1. 5
2. 6
3. 7
4. 8
5.

Answer : 6

- Question No. 47

Four words have been given, out of which three are alike in some manner and one is different. Select the one that is different.

Options :

1. Jacket
2. Coat
3. Blazer
4. Sweater
5.

Answer : Sweater

- Question No. 48

How many such letters are there in the following string each of which is preceded by a symbol and followed by a number?

T 8 & W 8 # Q 6 R & P T & 6 Q 9 $ D 8 @ 7 H % Y 3 G 5 $ 9 %

Options :

1. 5
2. 4
3. 6
4. 3
5.

Answer : 4

- Question No. 49

In a certain code language, 'WAZZES' is written as 'ZYCXHQ', and 'PRFJKO' is written as 'SPIHNM'. How will 'BOMBYX' be written in that language?

Options :

1. EQPBBW
2. DNPZAV
3. DMOYAW
4. EMPZBV
5.

Answer : EMPZBV

- Question No. 50

Select the number from among the given options that can replace the question mark (?) in the following series.

4, 13, 40, ?, 364, 1093

Options :

1. 180
2. 160
3. 120
4. 121

5.

Answer : 121

- Question No. 51

Select the option that is related to the third term in the same way as the second term is related to the first term.

Legs : Polio :: Eyes : ?

Options :

1. Cataract
2. Pneumonia
3. Dengue
4. Malaria
5.

Answer : Cataract

- Question No. 52

If ÷ is interchanged with − and × is interchanged with +, then which of the following expressions is correct?

Options :

1. 48 ÷ 16 + 8 − 3 × 8 = 19
2. 48 × 16 − 8 + 3 ÷ 8 = 19
3. 48 + 16 × 8 ÷ 3 − 8 = 19
4. 48 − 16 ÷ 8 × 3 + 8 = 19
5.

Answer : 48 − 16 ÷ 8 × 3 + 8 = 19

- Question No. 53

Select the number from the given options that can replace the question mark (?) in the following series.

83, 95, 88, ?, 93, 105, 98

Options :

1. 81
2. 92
3. 100
4. 102
5.

Answer : 100

- Question No. 54

Select the term from the given options that can replace the question mark (?) in the following series.

M, 14, O, 16, ?, 18, S, 20

Options :

1. P
2. S
3. Q
4. R
5.

Answer : Q

- Question No. 55

K, L, M, N, O, P, S are seven friends siting in a row facing north. L sits to the immediate right of K. K sits fourth to the right of M. N is an immediate neighbour of both P and S. The one who sits fourth to the left of S, sits at one of the extreme ends of the row. Who sits fourth from the right end of the row?

Options :

1. k

2. N
3. p
4. S
5.

Answer : N

- Question No. 56

Read the given statements and conclusions carefully. Assuming that the information given in the statements is true, even if it appears to be at variance with commonly known facts, decide which of the given conclusions logically follow(s) from the statements.

Statements:

1) All circles are squares.

2) Some squares are coloured.

3) Some circles are triangles.

Conclusions:

I. Some squares are triangles.

II. Some circles are coloured.

III. Some squares are circles.

Options :

1. Both conclusions I and III follow.
2. Only conclusion I follows.
3. Only conclusion III follows.
4. Only conclusion II follows.
5.

Answer : Both conclusions I and III follow.

- Question No. 57

Assuming the given statement to be true, find which of the following conclusions among given two is/are true.

Statement:

P ≤ T, P ≥ K ≥ R = E

Conclusions:

1. K > E

2. E = K

Options :

1. Only conclusion 1 is true.
2. Either conclusion 1 or 2 is true.
3. Both conclusions 1 and 2 are true.
4. Only conclusion 2 is true.
5.

Answer : Either conclusion 1 or 2 is true.

- Question No. 58

In a group of 102 students, Priya's rank is 25th from the top and Kusum's rank is 20th from the bottom. How many students are between Priya and Kusum?

Options :

1. 52
2. 57
3. 55
4. 58
5.

Answer : 57

- Question No. 59

Sahil is father of Akshita and Raj is son of Roohi. Aman is brother of Sahil. If Akshita is sister of Raj, then how is Roohi related to Aman?

Options :

1. Daughter
2. Mother
3. Brother's wife
4. Brother
5.

Answer : Brother's wife

- Question No. 60

Eight friends (A, B, C, D, E, F, G, H) sit around a circular table, all of them facing the centre. Only three people sit between G and D. D sits second to the right of F. C is a neighbor of D. A sits third to the left of B. H sits second to the right of C. E and A are not immediate neighbors of each other. Who is sitting between B and E, when counted from the left of E?

Options :

1. D
2. G
3. C
4. F
5.

Answer : F

- Question No. 61

Select the most appropriate ANTONYM of the word given in brackets in the following sentence, to fill in the blank.

The constables came running out, waving their big sticks, with the museum guards following close behind, _____(whispering) away.

Options :

1. yelling
2. beating
3. crying
4. murmuring
5.

Answer : yelling

- Question No. 62

Identify the idiom that conveys the meaning given in brackets.

When asked why he had lied, the student (**avoided talking**), narrating the events of the day.

Options :

1. beat out the bush
2. beat in the bush
3. beat behind the bush
4. beat around the bush
5.

Answer : beat around the bush

- Question No. 63

Select the most appropriate tense form of the verb given in brackets to fill in the blank.

I got up and wandered out to the balcony and _____ (stare) at the river.

Options :

1. staring

2. stared
3. was stared
4. had stared
5.

Answer : stared

- Question No. 64

In the following passage, some words have been deleted. Read the passage carefully and select the most appropriate option to fill in each blank.

"As I handed over the fifty rupee notes, the man _____ the note from my hand with a grin and cycled off quickly before we could argue: this _____ was getting expensive."

Options :

1. liberated, negotiating
2. deliberated, sabotaging
3. mutilated, holidaying
4. snatched, sleuthing
5.

Answer : snatched, sleuthing

- Question No. 65

Select the most appropriate ANTONYM of the given word.

Heinous

Options :

1. Revolting
2. Ritualistic
3. Glorious
4. Harmless

5.

Answer : Glorious

- Question No. 66

The following sentence has been split into four segments. Identify the segment that contains a grammatical error.

First, tell me / why are they / late to work / every other day.

Options :

1. First, tell me
2. every other day
3. late to work
4. why are they
5.

Answer : why are they

- Question No. 67

Select the most appropriate adverb to fill in the blank.

Would you mind driving _____ as I have motion-sickness?

Options :

1. slowing
2. slowingly
3. slowest
4. slowly
5.

Answer : slowly

- Question No. 68

Select the option in which the phrases are in correct order, thus forming a meaningful sentence.

Options :

1. in the year of 1945, / the successor of the League of Nations / United Nations Organization / came into being as
2. came into being as / the successor of the League of Nations / in the year of 1945, / United Nations Organization
3. came into being as / in the year of 1945, / United Nations Organization / the successor of the League of Nations
4. in the year of 1945, / United Nations Organization / came into being as / the successor of the League of Nations
5.

Answer : in the year of 1945, / United Nations Organization / came into being as / the successor of the League of Nations

- Question No. 69

Select the most appropriate option that can substitute the underlined word in the following sentence.

Sister Rose said coolly, "I hope that doesn't mean you become complacent, Jahan."

Options :

1. involved
2. uninterested
3. stubborn
4. passionate
5.

Answer : uninterested

- Question No. 70

Select the most appropriate punctuation mark to fill in the blank.

By the time we got inside _____ the two men had vanished.

Options :

1. ,
2. “
3. .
4. ?
5.

Answer : ,

- Question No. 71

Select the correctly spelt word.

Options :

1. Gaurded
2. Decieving
3. Embarras
4. Liaison
5.

Answer : Liaison

- Question No. 72

Identify the word that has been INCORRECTLY spelt in the given sentence.

We were now in the city, going slower in the **traffic** when Jahan **suddenly leened forward** and asked the driver to stop.

Options :

1. traffic
2. suddenly

3. leened
4. forward
5.

Answer : leened

- Question No. 73

Choose the correctly punctuated sentence.

Options :

1. The Bahai Temple is known for it's lotus shaped structure and quiet ambience
2. The Bahai Temple is known for its lotus-shaped structure and quiet ambience.
3. The Baha'i Temple is known for its lotus-shaped structure and quiet ambience.
4. The Bahai' Temple is known for it's lotus shaped structure and quiet ambience.
5.

Answer : The Baha'i Temple is known for its lotus-shaped structure and quiet ambience.

- Question No. 74

Select the most appropriate preposition to fill in the blank.

The big name-plate _____ his front door was in Hindi and English.

Options :

1. ahead
2. beyond
3. through
4. beside
5.

Answer : beside

- Question No. 75

ixamBee Prepare 50% Faster

Select the most appropriate option that can substitute the bold words in the following sentence.

It is their evidence that allowed me to get **a warrant** to search his house and we found stores full of stolen antiques.

Options :

1. an authorization
2. a need
3. an injunction
4. a denial
5.

Answer : an authorization

- Question No. 76

Select the most appropriate article to fill in the blank.

I have been looking for this file all over _____ place and you had it hidden away in your cupboard all the time!

Options :

1. an
2. a
3. the
4. No article
5.

Answer : the

- Question No. 77

Select the most appropriate article to fill in the blank.

Did you know Dutta flunked half of _____ Class Twelve during the practice board tests?

Options :

1. the
2. a
3. No article needed
4. an
5.

Answer : No article needed

- Question No. 78

Select the most appropriate idiom to fill in the blank.

Mona's appeal always seems to _____ of the authority so she finally left the job.

Options :

1. cut corners
2. boil the ocean
3. cool the heals
4. fall on deaf ears
5.

Answer : fall on deaf ears

- Question No. 79

Sentences of a paragraph are given below in jumbled order. Arrange the sentences in the correct order to form a meaningful and coherent paragraph.

A. As there were very few people around, we had to hang pretty far back so that Robin would not spot us.

B. After the noise and bustle of the main road it was suddenly very quiet.

C. Then the lane took a curve to the right and when we turned in, he had vanished.

D. The sun had vanished behind clouds and the lane was rather dark.

Options :

1. ABCD
2. CBAD
3. DBAC
4. DCBA
5.

Answer : DBAC

- Question No. 80

Select the option that can be used as a one-word substitute for the underlined group of words in the following sentence.

Numerous laws were passed during his term for recovering slaves who had turned into people who ran away from justice.

Options :

1. hermits
2. vagabonds
3. castaways
4. fugitives
5.

Answer : fugitives

- Question No. 81

The Orissa High Court is located in which of the following part of the Odisha state?

Options :

1. Bhubaneswar
2. Cuttack
3. Berhampur
4. Rourkela

ixamBee Prepare 50% Faster

5.

Answer : Cuttack

- Question No. 82

Which of the following states of India touches minimum state boundaries?

Options :

1. Odisha
2. Sikkim
3. Tamil Nadu
4. Kerala
5.

Answer : Sikkim

- Question No. 83

Which of the following is NOT a Fundamental Duty in the Indian Constitution?

Options :

1. To reside and settle in any part of the territory of India.
2. To defend the country and render national service when called upon to do so.
3. To value and preserve the rich heritage of our composite culture.
4. To develop a scientific temper, humanism and the spirit of inquiry and reform.
5.

Answer : To reside and settle in any part of the territory of India.

- Question No. 84

Gross Direct Tax collections for the Financial Year (FY) 2022-23 registered a growth of _____.

Options :

1. 50%
2. 30%
3. 35%
4. 45%
5.

Answer : 30%

- Question No. 85

Raghav Chadha is a Rajya Sabha member from which of the following Political Parties?

Options :

1. INC
2. AAP
3. AITC
4. AIADMK
5.

Answer : AAP

- Question No. 86

India Infrastructure Finance Company Ltd (IIFCL) was set up in the year _____.

Options :

1. 2009
2. 2006
3. 2007
4. 2008
5.

Answer : 2006

- Question No. 87

In which of the following months did DY Chandrachud take oath as the 50th Chief Justice of India?

Options :

1. October 2022
2. November 2022
3. September 2022
4. August 2022
5.

Answer : November 2022

- Question No. 88

The Udaygiri caves are located at _____ in Odisha state.

Options :

1. Cuttack
2. Angul
3. Bhubaneswar
4. Puri
5.

Answer : Bhubaneswar

- Question No. 89

In 1951-52, the first year of the National Sample Survey (NSS), the head-count ratio of poverty in India was deemed to be close to _____ of the population.

Options :

1. 45%
2. 61%

ixamBee Prepare 50% Faster

3. 58%
4. 51%
5.

Answer : 45%

- Question No. 90

As per the Census 2011, which of the following states has the lowest literacy rate?

Options :

1. Meghalaya
2. Mizoram
3. Nagaland
4. Odisha
5.

Answer : Odisha

- Question No. 91

Vide which of the following Acts was the Board of Control formed in the East India Company?

Options :

1. Regulating Act, 1773
2. Pitts India Act, 1784
3. Government of India Act, 1858
4. Charter Act, 1813
5.

Answer : Pitts India Act, 1784

- Question No. 92

As per the treaty of Amritsar 1809, what would be the boundary of Maharaja Ranjit Singh's Empire?

Options :

1. Lahore
2. Sutlej
3. Amritsar
4. Malwa
5.

Answer : Sutlej

- Question No. 93

In October 2022, which of the following political parties was allotted the 'two swords and shield' poll symbol by the election commission of India?

Options :

1. North East India Development Party
2. Shiv Sena
3. Kuki National Assembly
4. Balasahebanchi Shiv Sena
5.

Answer : Balasahebanchi Shiv Sena

- Question No. 94

The Constitution (Scheduled Tribes) Order (Amendment) Bill, 2021, was introduced in Rajya Sabha by whom among the following Ministers for Tribal Affairs?

Options :

1. Dharmendra Pradhan
2. Arjun Munda
3. Ashwini Vaishnaw
4. Pralhad Joshi

5.

Answer : Arjun Munda

- Question No. 95

Sultan Abu Bakr Shah was from which of the following dynasties?

Options :

1. Tughlaq dynasty
2. Ghori dynasty
3. Slave dynasty
4. Lodi dynasty
5.

Answer : Tughlaq dynasty

- Question No. 96

The receipts which neither create any liability nor reduce any asset are called _____.

Options :

1. revenue receipts
2. returns receipts
3. capital receipts
4. principal receipts
5.

Answer : revenue receipts

- Question No. 97

Pulicat Lake is a salt water lagoon on the Coromandel Coast of _____.

Options :

1. Andhra Pradesh
2. Karnataka
3. Odisha
4. Telangana
5.

Answer : Andhra Pradesh

- Question No. 98

Which of the following Articles of the Indian Constitution deal with cultural and educational rights?

Options :

1. Articles 22 and 23
2. Articles 24 and 25
3. Articles 26 and 27
4. Articles 29 and 30
5.

Answer : Articles 29 and 30

- Question No. 99

Which of the following articles of the Indian Constitution talk about citizenship?

Options :

1. Articles from 7 to 14
2. Articles from 6 to 12
3. Articles from 8 to 15
4. Articles from 5 to 11
5.

Answer : Articles from 5 to 11

- Question No. 100

Who formed the association in favour of widow remarriage in Madras Presidency?

Options :

1. Raja Ram Mohan Roy
2. Ishwar Chandra Vidyasagar
3. Veerasalingam Pantulu
4. Swami Dayanand Saraswati
5.

Answer : Veerasalingam Pantulu

Attempt Mock Test Now

All ixamBee Mock Test are FREE @ www.ixamBee.com